Name _____

Practice
11-1

Subtracting Groups of 10

Write the numbers to complete each number sentence.

1.

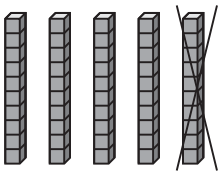

_____ tens − _____ ten = _____ tens

_____ − _____ = _____

2.

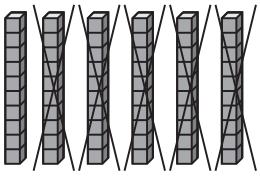

_____ tens − _____ tens = _____ ten

_____ − _____ = _____

3.

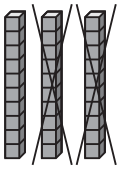

_____ tens − _____ tens = _____ ten

_____ − _____ = _____

Algebra

4.

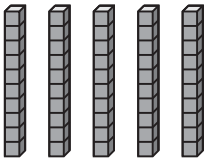

Cross out some tens in the picture.
Then fill in the number sentence.

5 tens − _____ tens = 3 tens

50 − _____ = 30

Copyright © Pearson Education, Inc., or its affiliates. All Rights Reserved.