Name _____

Practice
15-2

Problem Solving: Make an Organized List

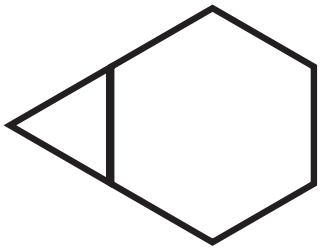

How many ways can you make this shape using pattern blocks?

1. Make a list.

Ways to Make 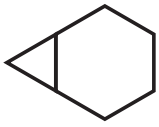				
Shapes I Used	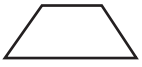	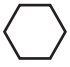	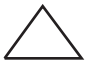	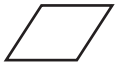
Way 1				
Way 2				
Way 3				
Way 4				
Way 5				
Way 6				

Journal

2. How many ways can you use pattern blocks to make a ▱? Explain.

Copyright © Pearson Education, Inc., or its affiliates. All Rights Reserved.