Name _____

Practice
2-10

Circle the number sentence that is true.
Draw a line through the number sentence that is false.
Then write another number sentence that is true about the model.

1.

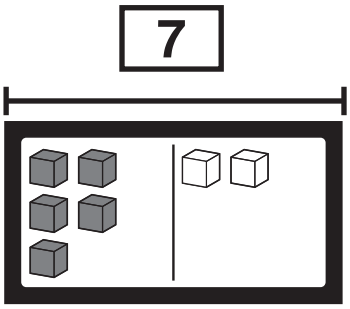

$5 = 2 - 7$

$2 = 7 - 5$

_____ − _____ = _____

2.

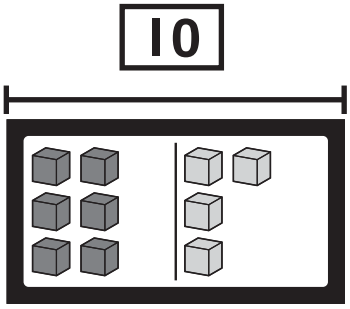

$4 = 10 - 6$

$4 - 6 = 10$

_____ = _____ − _____

3.

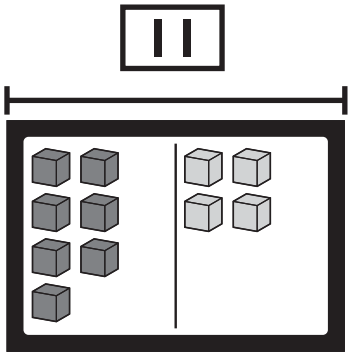

$11 = 4 - 7$

$7 = 11 - 4$

_____ − _____ = _____

4.

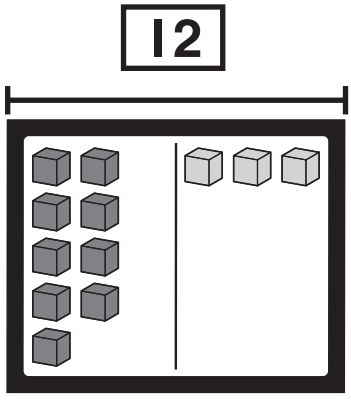

$9 = 12 - 3$

$9 - 12 = 3$

_____ = _____ − _____

5. Number Sense Circle the number sentence that is correct.

$4 - 3 = 5 - 1$ $8 - 4 = 9 - 5$

Copyright © Pearson Education, Inc., or its affiliates. All Rights Reserved.