Name _____

Practice
2-6

Stories About Comparing

Write a subtraction sentence.
Write how many more or fewer.

1.

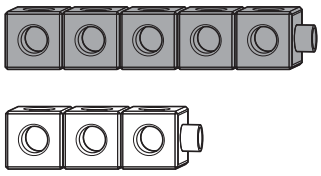

Sam sees 5 dogs.
Beth sees 3 dogs.
How many more dogs
does Sam see than Beth?

_____ − _____ = _____

_____ more dogs

2.

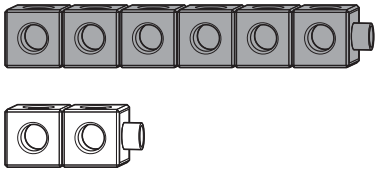

Duane has 6 tickets.
Mimi has 2 tickets.
How many fewer tickets
does Mimi have than Duane?

_____ − _____ = _____

_____ fewer tickets

Algebra

3.

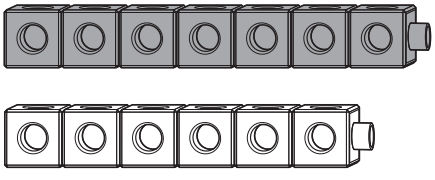

Use the picture.
Find the missing number.
7 − _____ = 1

Ⓐ 5

Ⓑ 6

Ⓒ 7

Ⓓ 8

Copyright © Pearson Education, Inc., or its affiliates. All Rights Reserved.