Name _____

Practice
3-2

Recognizing Numbers on a Ten-Frame

Write the number shown on each ten-frame.

1.

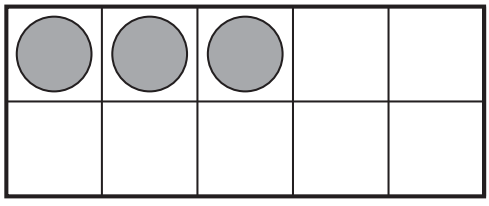

_____

2.

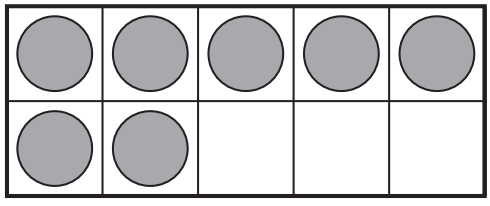

_____

Spatial Thinking

Draw the counters. Then write the number.

3.

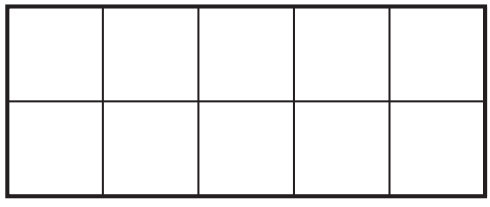

Rob uses a ten-frame.
He shows 5 and 3 more.
What number does he show?

_____

Number Sense

Draw the counters. Then solve the problem.

4.

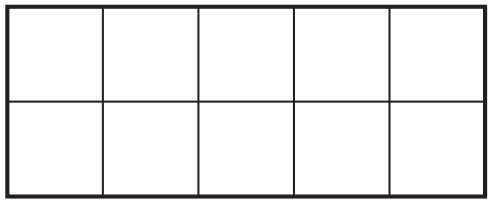

Abby says the ten-frame shows 5 and 2 more. Jake says it shows 3 away from 10.
What is the number in the ten-frame?

7	5	3	2
Ⓐ	Ⓑ	Ⓒ	Ⓓ

Copyright © Pearson Education, Inc., or its affiliates. All Rights Reserved.