Name _____

Practice
3-3

Parts of 10

Write the numbers that show ways to make 10.

1.

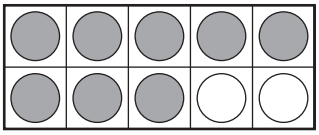

10 is 8 and 2.

2.

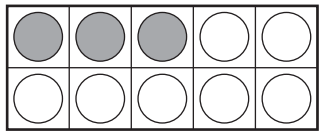

10 is _____ and _____.

3.

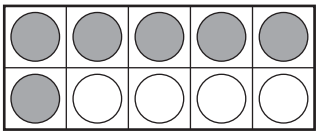

10 is _____ and _____.

4.

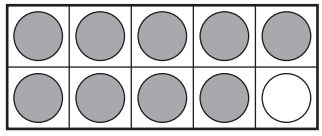

10 is _____ and _____.

5.

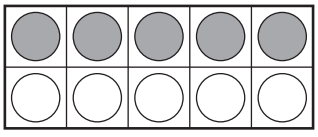

10 is _____ and _____.

6.

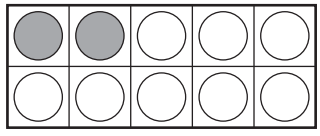

10 is _____ and _____.

Number Sense

7. Which numbers are parts of 10?

Ⓐ 1 and 8

Ⓑ 4 and 5

Ⓒ 7 and 3

Ⓓ 9 and 2

Copyright © Pearson Education, Inc., or its affiliates. All Rights Reserved.