Name _____

Practice
**4-9**

# Thinking Addition to 12 to Subtract

Think addition to help you subtract.

**1.**

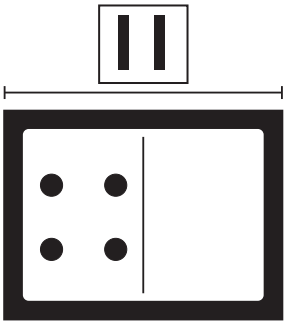


Think: 4 + _____ = 11

So, 11 − 4 = _____.

**2.**

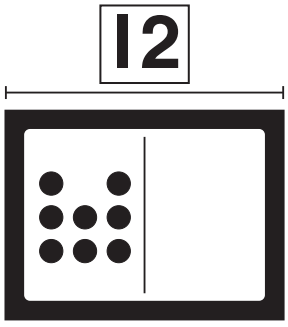


Think: 8 + _____ = 12

So, 12 − 8 = _____.

**3.**

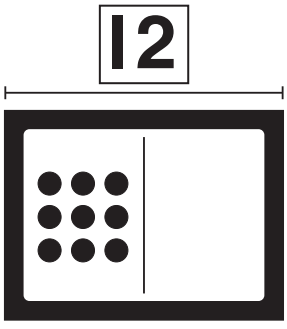


Think: 9 + _____ = 12

So, 12 − 9 = _____.

**4.**

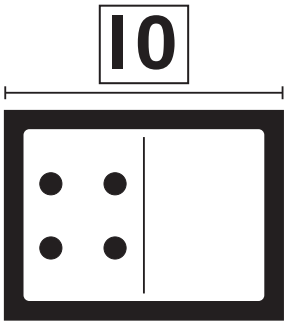


Think: 4 + _____ = 10

So, 10 − 4 = _____.

## Problem Solving

**5.** Mark scores 6 points. Amy scores 11 points.
How many points does Mark need to tie the game?
Write a number sentence to solve.

_____ ◯ _____ = _____

_____ points



Copyright © Pearson Education, Inc., or its affiliates. All Rights Reserved. 